Worksheet 1

Find the rule for the following number patterns.

1. 3, 6, 9, 12, 15, ……..
2. 4, 8, 16, 32, 64, ……..
3. 1, 3, 9, 27, 81, ……..
4. 22, 19, 16, 13, 10, …….

Draw the next figure in the following geometric patterns.

5. 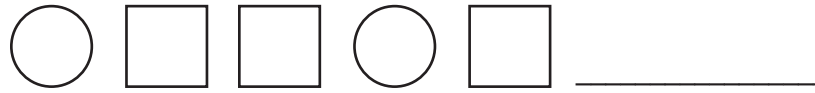

6. 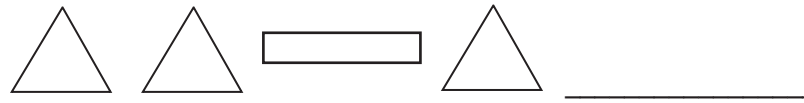

7. 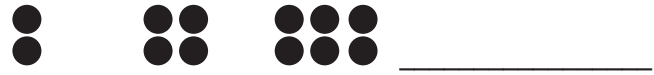

8 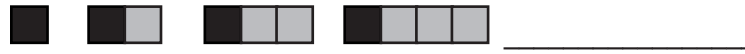

9. Draw the letter A and draw its line of symmetry.
10. Draw the letter H and draw its lines of symmetry.

Worksheet 2

Find the rule for the following number patterns.

1. 2, 4, 6, 8, 10, _____
2. 5, 15, 25, 35, 45, _____
3. 21, 17, 13, 9, 5, _____
4. 18, 15, 12, 9, 6, _____

Draw the next figure in the following geometric patterns.

5. 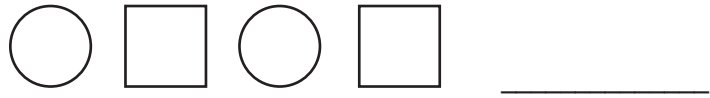
_____

6. 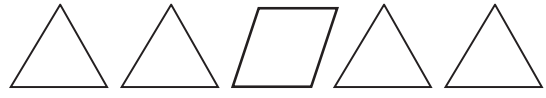
_____

7. 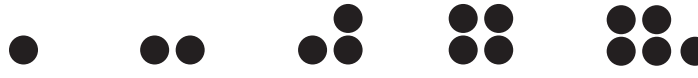
_____

8. 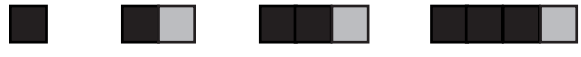
_____

9. Draw the letter T and draw its line of symmetry.
10. Draw the letter X and draw its 2 lines of symmetry.

Answers to Worksheet 1

1. Start with 3 and add 3 to get the next number.
2. Start with 4 and multiply by 2 to get the next term.
3. Start with 1 and multiply by 3 to get the next term.
4, Start with 22 and subtract 3 to get the next term.

5. 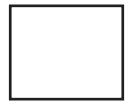

6. 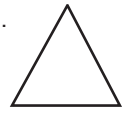

7. 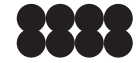

8. 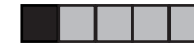

9. 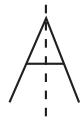

10. 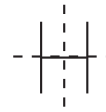

Answers to Worksheet 2

1. Start with 2 and add 2 to get the next number.
2. Start with 5 and add 10 to get the next term.
3. Start with 21 and subtract 4 to get the next term.
4. Start with 18 and subtract 3 to get the next term.

5. 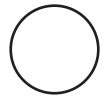

6. 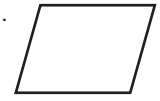

7. 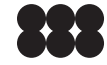

8. 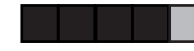

9. 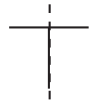

10. 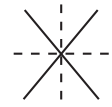